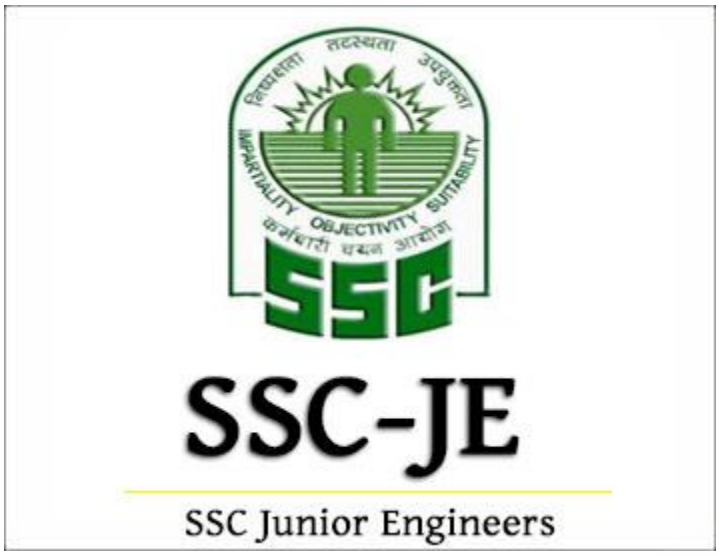

(Papers) SSC Junior Engineer Exam Paper - 2018 "held on 27 Jan 2018" Afternoon Shift

(General Intelligence & Reasoning)

QID : 601 - In the following question, select the related word pair from the given alternatives.

Court : Judge : : ? : ?

Options:

1) School : Teacher

2) Factory : Wages

3) Company : Shares

4) Restaurant : Food

Correct Answer: School : Teacher

QID : 602 - In the following question, select the related word from the given alternatives.

AC : Cool : : Heater : ?

Options:

1) Electricity

2) Ray

3) Heat

4) Shine

Correct Answer: Heat

QID : 603 - In the following question, select the related word from the given alternatives.

Milk : Drink : : Food : ?

Options:

1) Drink

2) Hot

3) Table

4) Eat

Correct Answer: Eat

QID : 604 - In the following question, select the related letters from the given alternatives.

DRUM : JXAS : : CROP : ?

Options:

1) AZSN

2) IXUV

3) UNSV

4) JYVX

Correct Answer: IXUV

QID : 605 - In the following question, select the related letters from the given alternatives.

TOMB : ZOMV : : LYMP : ?

Options:

1) PMSP

2) FNCF

3) NOWN

4) NSHN

Correct Answer: NOWN

QID : 606 - In the following question, select the related letters from the given alternatives.

STOP : WQSM : : MORK : ?

Options:

1) QLVH

2) SLMH

3) QPVS

4) QLMT

Correct Answer: QLVH

QID : 607 - In the following question, select the related number from the given alternatives.

41 : 62 : : 37 : ?

Options:

1) 60

2) 58

3) 74

4) 82

Correct Answer: 58

QID : 608 - In the following question, select the related number from the given alternatives.

63 : 108 : : 42 : ?

Options:

1) 32

2) 8

3) 16

4) 12

Correct Answer: 8

QID : 609 - In the following question, select the related number from the given alternatives.

7 : 346 : : 9 : ?

Options:

1) 515

2) 343

3) 732

4) 636

Correct Answer: 732

QID : 610 - In the following question, select the odd word from the given alternatives.

Options:

1) River

2) Sea

3) Lake

4) Land

Correct Answer: Land

QID : 611 - In the following question, select the odd word from the given alternatives.

Options:

1) Eagle

2) Sparrow

3) Rabbit

4) Parrot

Correct Answer: Rabbit

QID : 612 - In the following question, select the odd word from the given alternatives.

Options:

1) Atlantic Ocean

2) Australian Ocean

3) Pacific Ocean

4) Indian Ocean

Correct Answer: Australian Ocean

QID : 613 - In the following question, select the odd letters from the given alternatives.

Options:

1) DGJ

2) QTW

3) RUY

4) XAD

Correct Answer: RUY

QID : 614 - In the following question, select the odd letters from the given alternatives.

Options:

1) WTQ

2) YVS

make MY exam

3) TQN

4) FCX

Correct Answer: FCX

QID : 615 - In the following question, select the odd letters from the given alternatives.

Options:

1) SNI

2) PKE

3) FAV

4) YTO

Correct Answer: PKE

QID : 616 - In the following question, select the odd number pair from the given alternatives.

Options:

1) 41 – 54

2) 59 – 72

3) 54 – 77

4) 66 – 79

Correct Answer: 54 – 77

QID : 617 - In the following question, select the odd number from the given alternatives.

Options:

1) 16 – 24

2) 17 – 23.5

3) 18 – 27

4) 19 – 28.5

Correct Answer: 17 – 23.5

QID : 618 - In the following question, select the odd number pair from the given alternatives.

Options:

1) 22 – 55

2) 26 – 65

3) 30 – 85

4) 38 – 95

Correct Answer: 30 – 85

make MY exam

QID : 619 - Arrange the given words in the sequence in which they occur in the dictionary.

1. Consideration
2. Consist
3. Conquer
4. Connect
5. Confusion

Options:

1) 45312

2) 54312

3) 31542

4) 13542

Correct Answer: 54312

QID : 620 - According to dictionary, which of the following word will come at THIRD position?

1. Emergence
2. Eminent
3. Eligible
4. Element
5. Elated

Options:

1) Eligible

2) Eminent

3) Element

4) Emergence

Correct Answer: Eligible

QID : 621 - From the given alternatives, according to dictionary, which word will come at LAST position?

Options:

1) Hobble
2) Historic
3) Hinder
4) Hold

make MY exam

Correct Answer: Hold

QID : 622 - A series is given with one term missing. Select the correct alternative from the given ones that will complete the series.

MOB, UWJ, CER, KMZ, ?

Options:

1) IMV

2) LKF

3) SUH

4) FIR

Correct Answer: SUH

QID : 623 - A series is given with one term missing. Select the correct alternative from the given ones that will complete the series.

FQ, JW, NC, ?

Options:

1) OP

2) QH

3) SV

4) RI

Correct Answer: RI

QID : 624 - A series is given with one term missing. Select the correct alternative from the given ones that will complete the series.

L, G, B, ?, R, M

Options:

1) A

2) V

3) W

4) X

Correct Answer: W

QID : 625 - In the following question, select the missing number from the given series.

76, 23, 99, 122, 221, ?

Options:

1) 447

2) 528

3) 343

4) 329

Correct Answer: 343

QID : 626 - In the following question, select the missing number from the given series.

46, 235, 945, 2840, 5685, ?

Options:

1) 7218

2) 6380

3) 7445

4) 5690

Correct Answer: 5690

QID : 627 - In the following question, select the missing number from the given series.

13, 13, 19.5, 39, 97.5, ?

Options:

1) 393.5

2) 191

3) 312

4) 292.5

Correct Answer: 292.5

QID : 628 - Five cars are parked in a line. Honda is between BMW and Suzuki, Toyota is ahead of Mercedes. Suzuki is ahead of Toyota. Which is the second car in the line?

Options:

1) BMW

2) Suzuki

3) Honda
4) Toyota
Correct Answer: Honda

QID : 629 - At a wedding A said to B that the groom was her sister's son. B said that the bride was the daughter -in-law of his brother. How are A and B related to each other?
Options:
1) B is A's brother's wife's sister.
2) A is B's wife's brother's sister.
3) A is B's brother's wife's sister.
4) B is A's wife's brother's sister.
Correct Answer: A is B's brother's wife's sister.

QID : 630 - From the given alternative words select the word which cannot be formed using the letters of the given word.

FORFEITURE

Options:
1) forte
2) urate
3) route
4) fruit
Correct Answer: urate

QID : 631 - If CONTEND is coded as XLMGVMW, then how will SAY be coded as?
Options:
1) HZB
2) UCA
3) RZX
4) TBZ
Correct Answer: HZB

QID : 632 - In a certain code language, 8193 means 'sow and you reap', 9862 means 'you and I go' and 8534 means 'pig and sow eat'. Find the code for 'sow'.

Options:

1) 8

2) 1

3) 9

4) 3

Correct Answer: 3

QID : 633 - In a certain code language, '+' represents '-', '-' represents 'x', 'x' represents '÷' and '÷' represents '+'. Find out the answer to the following question.

120 x 8 - 25 ÷ 36 + 6 = ?

Options:

1) 965

2) 405

3) 25

4) 73

Correct Answer: 405

QID : 634 - If 19 $ 266 = 14 and 8 $ 160 = 20, then find the value of 9 $ 54 = ?

Options:

1) 6

2) 63

3) 45

4) 3

Correct Answer: 6

QID : 635 - If A $ B means A is son of B, A # B means A is brother of B and If A * B means A is father of B, then what does X * Y # Z $ W mean?

Options:

1) X is son's son of Z

2) X is father's father of Z

3) X is son of Z

4) X is father of Z

Correct Answer: X is father of Z

QID : 636 -

Select the missing number from the given responses

दिए गए विकल्पों में से लुप्त संख्या चुनिए।

7	4	3
4	10	?
1	5	-4

Options:

1) -6

2) 1

3) -1

4) 14

Correct Answer: -6

QID : 637 - Which of the following terms follows the trend of the given list?

ABACBABAB, ABCABABAB, ACBABABAB, CABABABAB, ABABABABC, _____.

Options:

1) ABABABCAB

2) ABABACBAB

3) ABABCABAB

4) ABABABACB

Correct Answer: ABABABACB

QID : 638 - A auto picks a passenger and travels West 3.5 km, then it turns to its left and rides for another 2.5 km, then it turns East and rides for 6.5 km, then it turns to its left and rides 2.5 km. Where is the auto now with respect to its starting position?

Options:

1) 3 km East

2) 3 km West
3) 10 km East
4) 10 km West
Correct Answer: 3 km East

QID : 639 - Two taxis start from the same stand. Taxi A travels 10 km North, then turns to its right and travels a further 7 km. Meanwhile Taxi B travels 6 km West, then Turns South and travels 5 km, then it turns to its left and travels 13 km. Where is Taxi B with respect to Taxi A?
Options:
1) 15 km North
2) 15 km South
3) 5 km South
4) 5 km North
Correct Answer: 15 km South

QID : 640 - In the question two statements are given, followed by two conclusions, I and II. You have to consider the statements to be true even if it seems to be at variance from commonly known facts. You have to decide which of the given conclusions, if any, follows from the given statements.
Statement I: All sky is blue
Statement II: Some red is sky
Conclusion I: Some red is blue
Conclusion II: All red is blue
Options:
1) Only conclusion I follows
2) Only conclusion II follows
3) Both conclusions I and II follow
4) Neither conclusion I nor conclusion II follows
Correct Answer: Only conclusion I follows

QID : 641 - In the question three statements are given, followed by three conclusions, I, II and III. You have to consider the statements to be true even if it seems to be at variance from commonly known facts. You have to decide which of the given conclusions, if any, follows from the given statements.

www.makemyexam.in - Powered by IBT

Statement I: All race is running

Statement II: Some running is sports

Statement III: Some race is athletics

Conclusion I: Some running is athletics

Conclusion II: All athletics is sports

Conclusion III: Some running is race

Options:

1) Only conclusions I and II follow

2) Only conclusions II and III follow

3) Only conclusions I and III follow

4) All conclusions I, II and III follow

Correct Answer: Only conclusions I and III follow

QID : 642 -

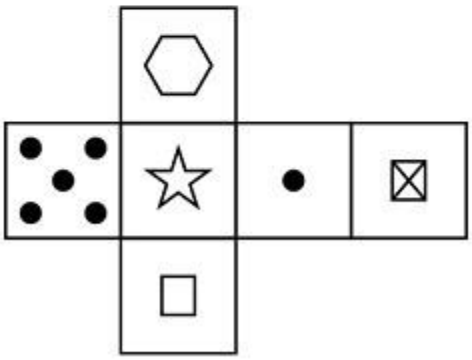

Which of the following cube in the answer figure cannot be made based on the unfolded cube in the question figure?

निम्नलिखित उत्तर आकृति में से कौन सा घन दिए गए प्रश्न आकृति में खुले घन से बनाया नहीं जा सकता?

Options:

1)

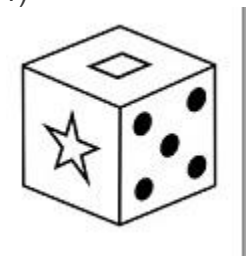

2)

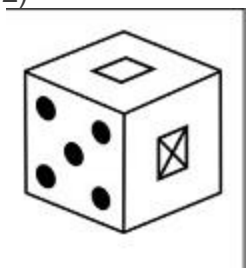

3)

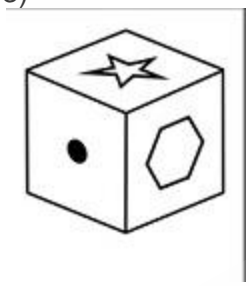

4)

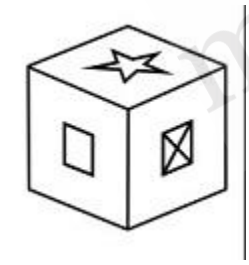

Correct Answer:

QID : 643 -

Options:

1)

2)

3)

4)

Correct Answer:

QID : 644 -

Options:

1) EF

2) HB

3) GE

4) DG

Correct Answer: DG

QID : 645 -

Options:

1)

2)

3)

4)

make MY exam

Correct Answer:

QID : 646 -

Options:

1)

2)

3)

4)

Correct Answer:

QID : 647 -

Options:

1)

2)

3)

4)

Correct Answer:

make MY exam

QID : 648 -

Options:

1)

2)

3)

4)

Correct Answer:

QID : 649 -

Options:

1)

2)

3)

4)

Correct Answer:

make MY exam

www.makemyexam.in - Powered by IBT

QID : 650 -

Options:

1) 21,78,42,56

2) 32,54,98,31

3) 33,77,21,12

4) 20,96,56,77

Correct Answer: 20,96,56,77

make MY exam