Memory based Reasoning Questions

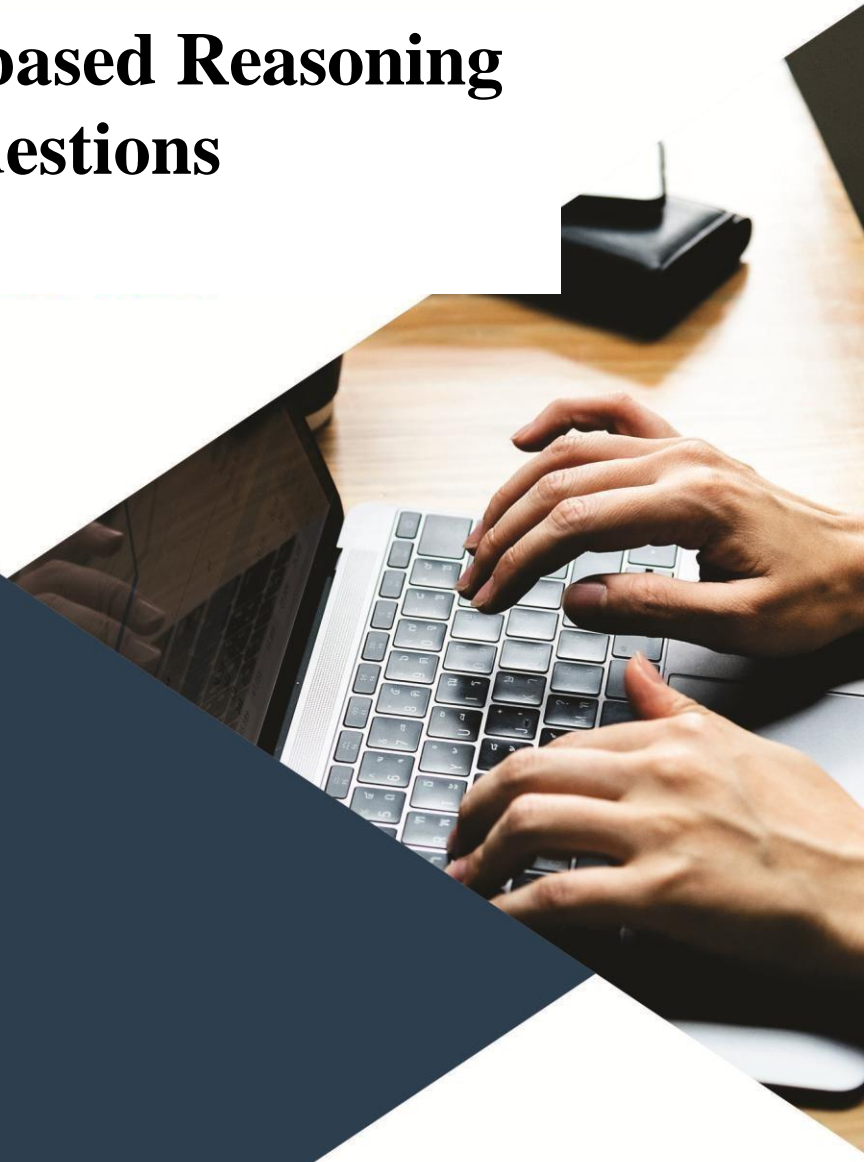

SSC CHSL Tier-I 2021

make MY exam

Download India's #1 Competitive Exam Prep. App

ANDROID APP ON Google play

Download on the App Store

www.makemyexam.in support@makemyexam.in

Q1: A series is given, with one term missing. Choose the correct alternative from the given ones that will complete the series.
3, 5, 7, 25, _____
A. 55
B. 95
C. 98
D. 57
Ans: B.
Explanation:
3 × 1 + 2 = 5
5 × 2 - 3 = 7
7 × 3 + 4 = 25
25 × 4 - 5 = 95

Q2: Choose the odd one out from the following options.
A. EHFI
B. ADBE
C. JNKO
D. GIHL
Ans: D.
Explanation: Pattern: +3, +1, +4 is followed from the starting letter for all options except D.

Q3: Select the related word/letters/number from the given alternatives.
6 : 46 : : 12 : _____
A. 186
B. 174
C. 154
D. 156
Ans: C.
Explanation:
Pattern: $(6)^2 + 10 = 46$, so $(12)^2 + 10 = 154$.

Q4: Choose the odd numeral pair.
A. (16, 23, 30)
B. (11, 18, 25)
C. (24, 31, 36)
D. (20, 27, 34)
Ans: C.
Explanation:
Pattern: +7 for the numerals in all options except C.
24 + 7 = 31, 31 + 7 = 38

Q5: A series is given, with one term missing. Choose the correct alternative from the given ones that will complete the series.
GJM, PSV, YBE, _____
A. HKL
B. HKN
C. HKM
D. GKN
Ans: B.
Explanation:
Pattern: +3 for all the letters. So answer should be B (HKN).

Q6: Select the related word/letters/number from the given alternatives.
Copy : Pages : : Pen : _____
A. Water
B. Pencil
C. Ink
D. Writing
Ans: C.
Explanation:
Pattern: As copy contains pages. Similarly Pen contains ink. So answer should be C.

Q7: Arrange the following words as per order in the dictionary.
(i) Bacillus (ii) Backbend (iii) Backbone (iv) Baccarat
A. iii, ii, i, iv
B. iii, i, iv, ii
C. iv, i, ii, iii
D. i, ii, iv, ii
Ans: C.
Explanation:
Dictionary Order: (iv) Baccarat, (i) Bacillus, (ii) Backbend, (iii) Backbone

Q8: If in a certain coded language, "SAFETY" is coded as "HZUVGB". Then how will "NOURISH" be coded in the same language?
A. MLFIRHS
B. MLIFRHS
C. MLFIHRS
D. MFLIHRS
Ans: A.
Explanation: Pattern: Reverse alphabets of all the letters of word.

Thus “NOURISH” is coded as “MLFIRHS”.

Q9: In the following question, choose the correct mirror image from the alternatives.

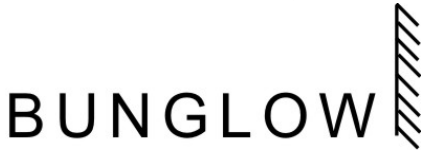

A.
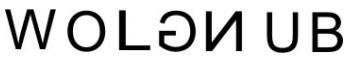

B.
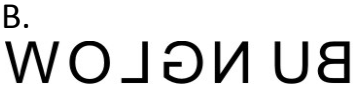

C.
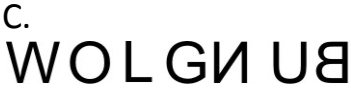

D.
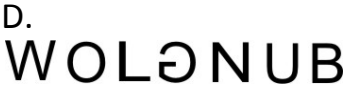

Ans: B.

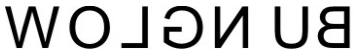

Explanation:

Q10: Three statements are given below, assuming the statements to be true, even if they seem to be at variance with commonly known facts, decide which of the following conclusion definitely follows.

Statements:

Some Scarfs are masks.

All masks are socks.

Some socks are gloves.

A. Some scarfs are gloves.

B. No mask is scarf.

C. Some scarfs are socks.

D. No glove is mask.

Ans: C.

Explanation:

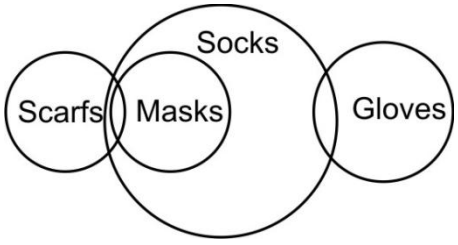

Q11: Which number will replace the question mark (?) in the following series.

14, 20, 26, 32, ?

A. 40

B. 38

C. 36

D. None of these

Ans: B.

Explanation: Pattern: +6

With this pattern, 32 + 6 = 38

Q12: In the following question, select the word related to the given word.

Cow : Milk :: Hen : ____

A. Chicken

B. Egg

C. Butter

D. Milk

Ans: B.

Explanation: As cow gives milk. Similarly Hen gives eggs.

Q13:

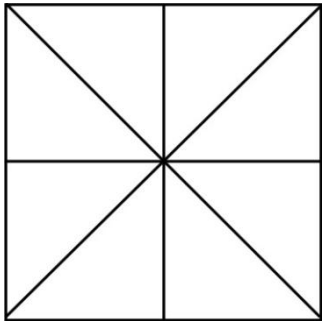

How many triangles do the following square contains?

A. 15

B. 14

C. 17

D. 16

Ans: D.

Explanation: Figure has 16 triangles. So answer should be C.

Q14: If '+' means 'divided by', '×' means 'added to', '-' means 'multiplied by' and '÷' means 'subtracted from' then 84 × 27 + 9 - 4 ÷ 16?

A. 87

B. 88

C. 80

D. 85

Ans: C.

Explanation: 84 + 27 ÷ 9 × 4 - 16

84 + 3 × 4 – 16

84 + 12 - 16

84 – 4 = 80

Q15: If A means “multiplied by”, B means “subtracted from”, C means “divided by”, D

means "addition to", then what is the value of 343 C 49 A 30 B 40 D 80?

A. 254
B. 250
C. 260
D. 236

Ans: B.

Explanation:

343 ÷ 49 × 30 – 40 + 80
= 7 × 30 – 40 + 80
= 210 – 40 + 80
= 290 – 40
=250

Q16: If in a certain coded language, "LEAF" is coded as "360". Then how will "REST" be coded in the same language?

A. 34200
B. 34600
C. 34800
D. None of the above

Ans: A.

Explanation: Pattern: Product of the place value of alphabets.

REST is coded as 18 × 5 × 19 × 20 = 34200

Q17: If C means "brother", F means "sister", J means "mother", L means "father", D means "son", G means "daughter" and H means "uncle". According to this if the relation is Ankush D Hema J Jiya G Nikhil C Jatin; Jatin H Ankush. Then how Hema is related to Jatin?

A. Sister
B. Sister in law
C. Daughter
D. Niece

Ans: B.

Explanation:

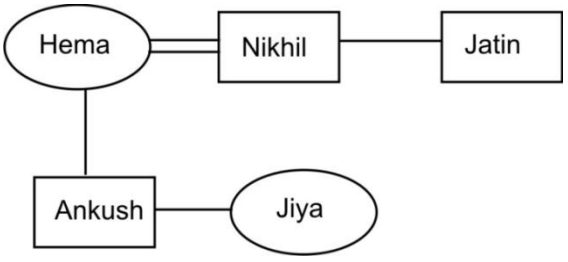

Q18: Which of the following options cannot be formed using the letters of the word "SATISFACTION"?

A. FACT
B. FRACTION
C. SATICAT
D. NOTICAF

Ans: B.

Explanation: All options can be formed except B.

Q19:

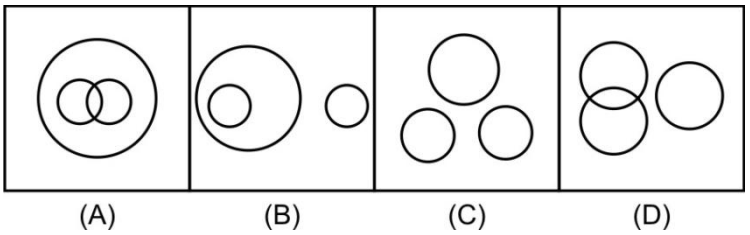

Which of the following Venn diagram best represents the relationship between following three words?

Male, Brother, Father

A. (C)
B. (D)
C. (B)
D. (A)

Ans: D. (A)

Explanation: A male can be brother or father or both. So (A) figure depicts the best relationship.

Q20: Choose the odd one out from the following options.

A. 12 :: 1728
B. 15 :: 3375
C. 29 :: 841
D. 16 :: 4096

Ans: C.

Explanation: Pattern: Second number is the cube of first number in all the options except C. $(29)^2 = 841$

Are you Preparing for Govt. Jobs

Download make exam App now

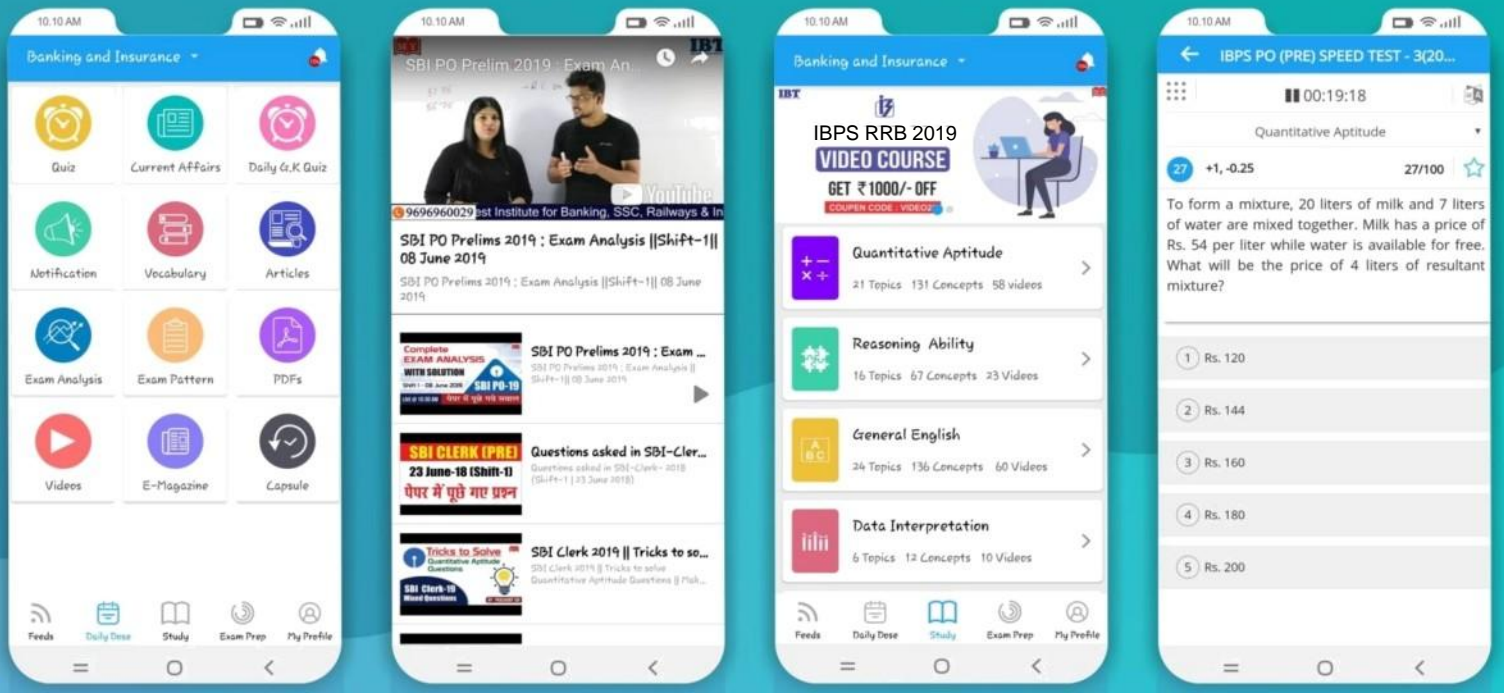

OUR VIDEO CO URSES

BANK ALL EXAMS
Video Course
& Test Series
Only ` 4599/-
• 395 V'ic/eos
0 99152-28862
• 100 Tests

SSC ALL EXAMS
Video Course
b Test Series
Only ` 3999/-
• 671 V'ir/eos
a 99152-28862
• 100 Tests

IBPS RRB ASST.-PRE
Video Course
& Test Series
Only ` 2599/-
• 252 V'ic/eos
la 99152-28862
• 20 Tests

IBPS RRB OFFICER-PRE
Video Course
b Test Series
Only ` 2599/-
252 V'/c/eos
0 99152-28862
• 20 7ests

IBPS PO PRE EXAM
Video Course
ñ Test Series
Only ` 2999/-
• J27Var/eos
0 99152-28862
• 20 Tests

NVS LDC - CBT EXAM
VIDEO COURSE
Only ` 2499/-
• 336 Videos
0 99152-28862

Download India's #1 Competitive Exam Prep. App

ANDROID APP ON Google play

Download on the App Store